Умножение по матрице(кратное 10) Имя:

Используйте матрицу для решения задачи.

1) 26×20 =

2) 20×22 =

3) 29×20 =

4) 20×29 =

5) 25×20 =

6) 20×28 =

Ответы

1. _____
2. _____
3. _____
4. _____
5. _____
6. _____

1-6	83	67	50	33	17	0

Умножение по матрице(кратное 10) Имя: **Ключ к правильным ответам**

Используйте матрицу для решения задачи.

1)

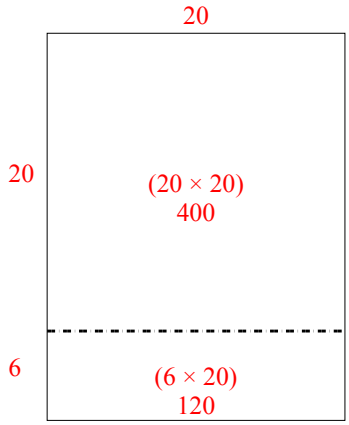

26×20 =

2)

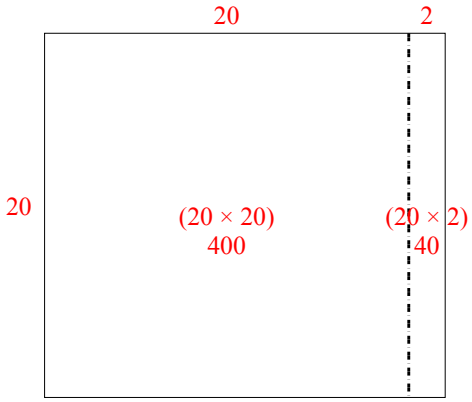

20×22 =

3)

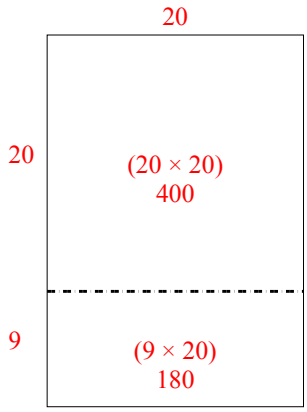

29×20 =

4)

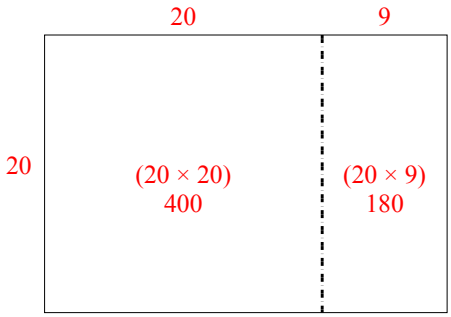

20×29 =

5)

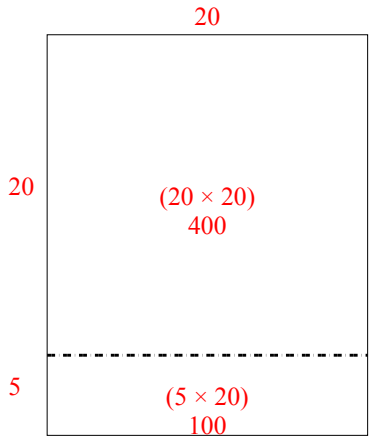

25×20 =

6)

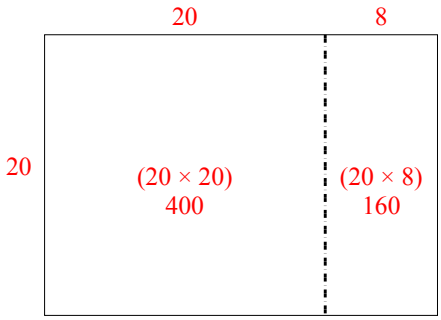

20×28 =

Ответы

1. **520**
2. **440**
3. **580**
4. **580**
5. **500**
6. **560**

1-6	83	67	50	33	17	0