Подсчет фигур

Имя:

**Подсчитайте количество данных фигур**

**1)**

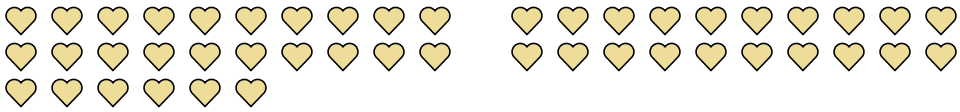

**2)**

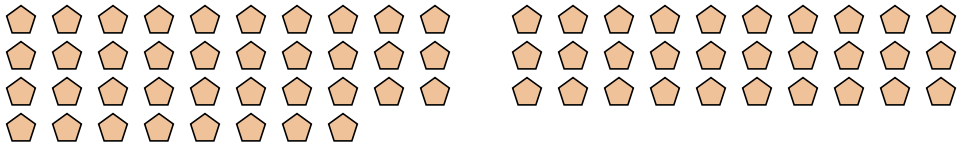

**3)**

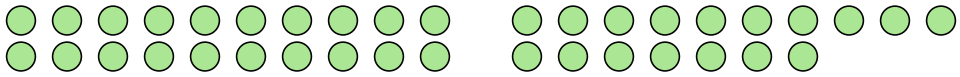

**4)**

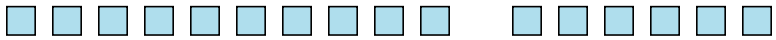

**5)**

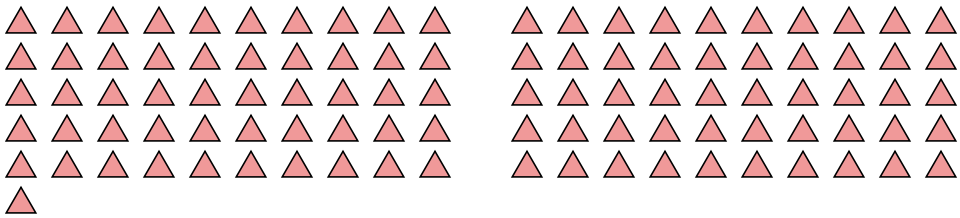

**Ответы**

1. _____

2. _____

3. _____

4. _____

5. _____

| 1-5 | 80 | 60 | 40 | 20 | 0 |
|---|---|---|---|---|---|

Подсчет фигур

Имя: Ключ к правильным ответам

**Подсчитайте количество данных фигур**

1) 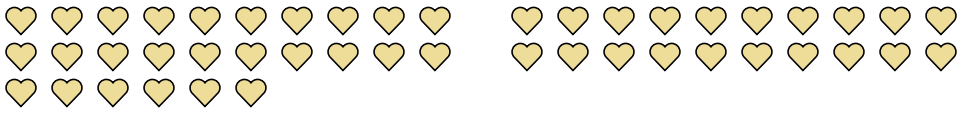

2) 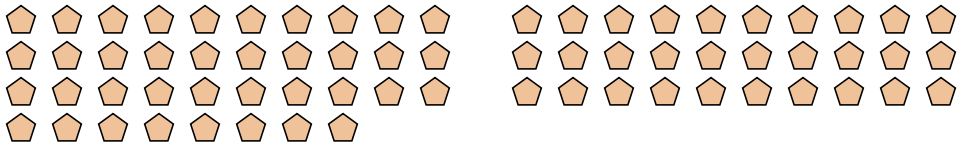

3) 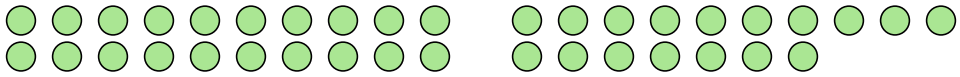

4) 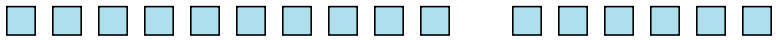

5) 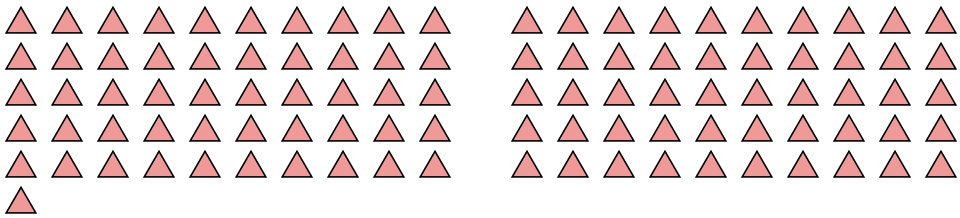

**Ответы**

1. 46
2. 68
3. 37
4. 16
5. 101



| 1-5 | 80 | 60 | 40 | 20 | 0 |
|---|---|---|---|---|---|