Подсчет фигур

Имя:

Подсчитайте количество данных фигур

1) 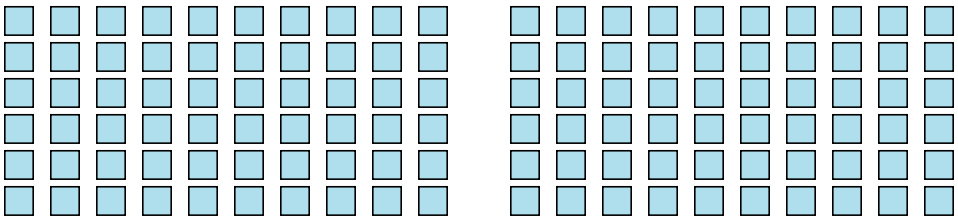

2) 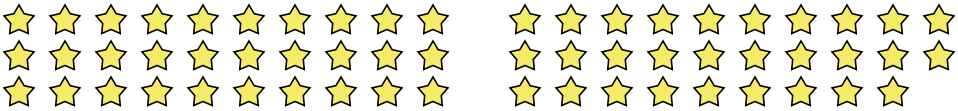

3) 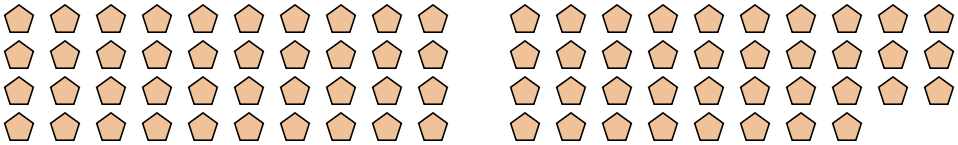

4) 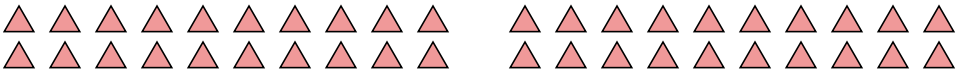

5) 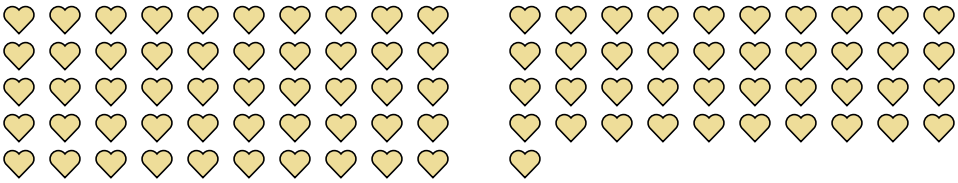

Ответы

1. _____

2. _____

3. _____

4. _____

5. _____

1-5	80	60	40	20	0

Подсчет фигур

Имя: **Ключ к правильным ответам**

Подсчитайте количество данных фигур

1) 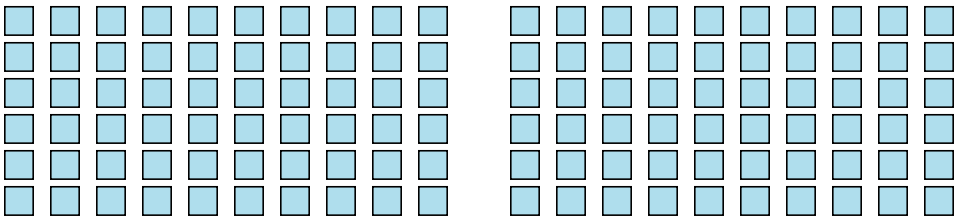

2) 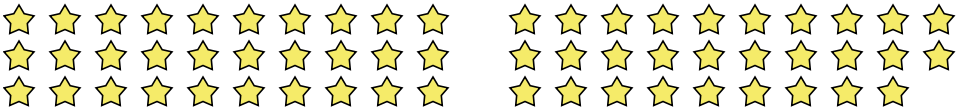

3) 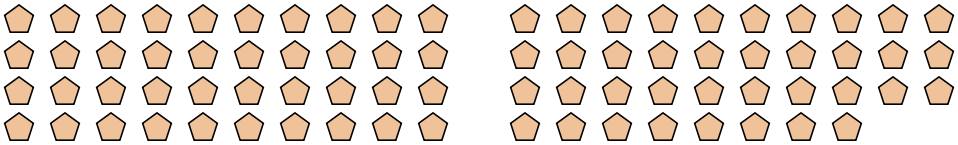

4) 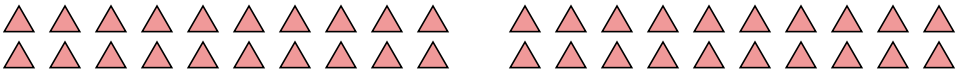

5) 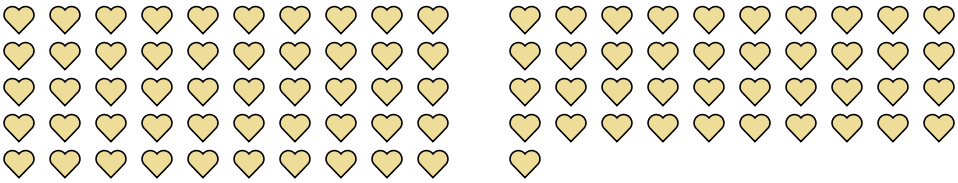

Ответы

1. **120**
2. **59**
3. **78**
4. **40**
5. **91**

1-5	80	60	40	20	0