Подсчет фигур

Имя:

Подсчитайте количество данных фигур

1) 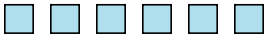

2) 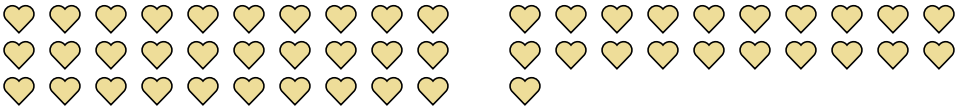

3) 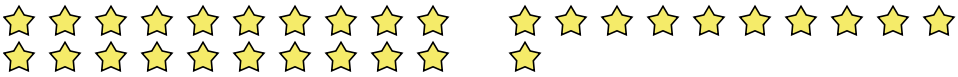

4) 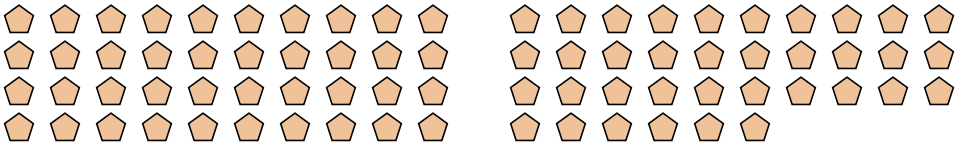

5) 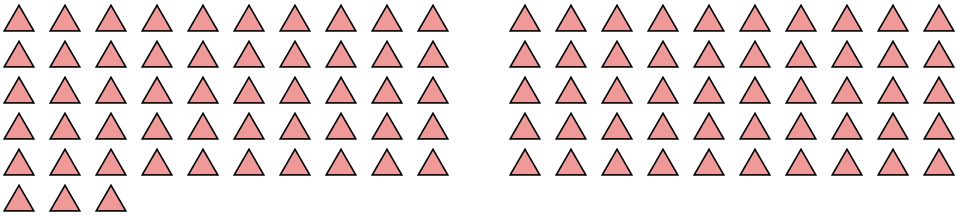

Ответы

1. _____

2. _____

3. _____

4. _____

5. _____

1-5	80	60	40	20	0

Подсчитайте количество данных фигур

1) 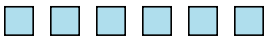

2) 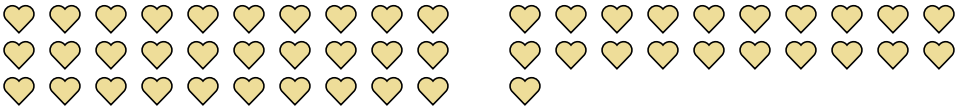

3) 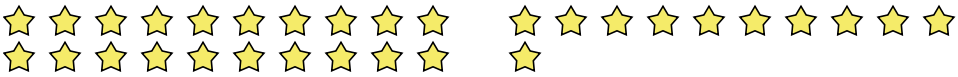

4) 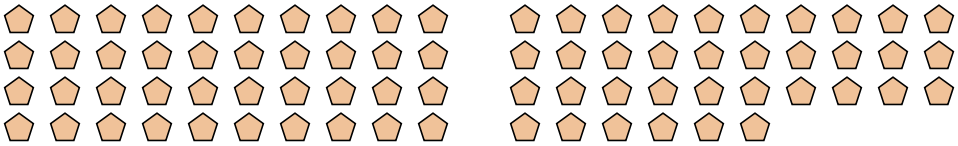

5) 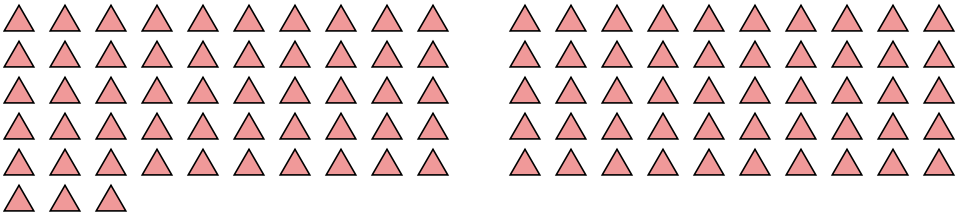

Ответы

1. 6
2. 51
3. 31
4. 76
5. 103

1-5	80	60	40	20	0