Подсчет фигур

Имя:

Подсчитайте количество данных фигур

1) 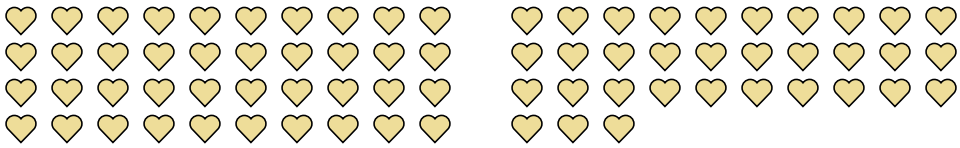

2) 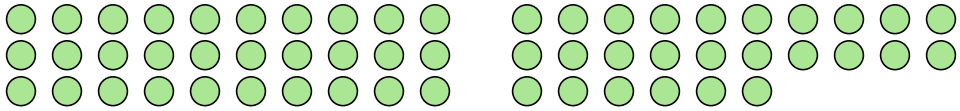

3) 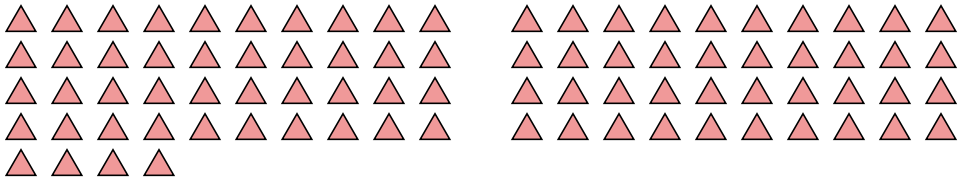

4) 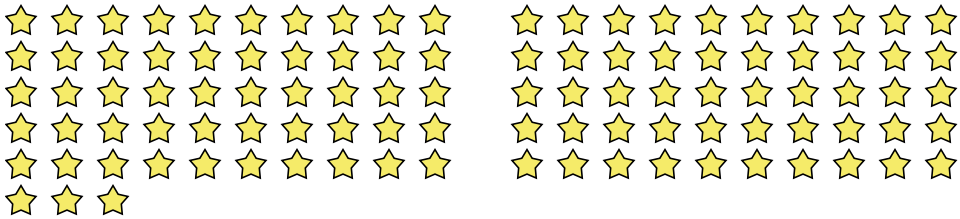

5) 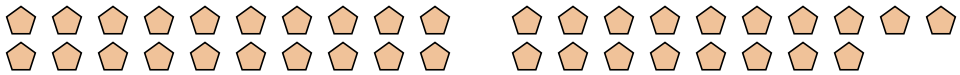

Ответы

1. _____

2. _____

3. _____

4. _____

5. _____

1-5	80	60	40	20	0

Подсчет фигур

Имя: Ключ к правильным ответам

Подсчитайте количество данных фигур

1) 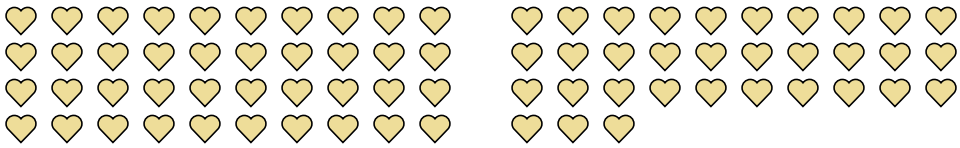

2) 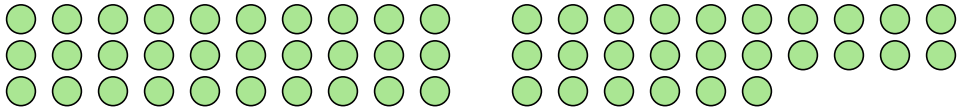

3) 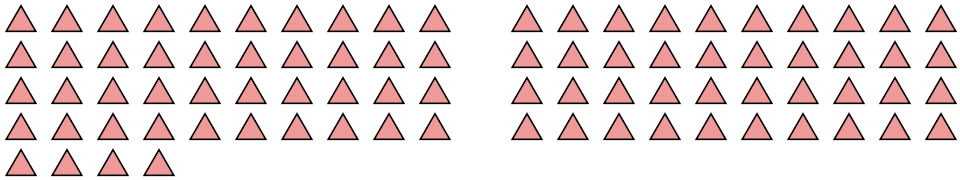

4) 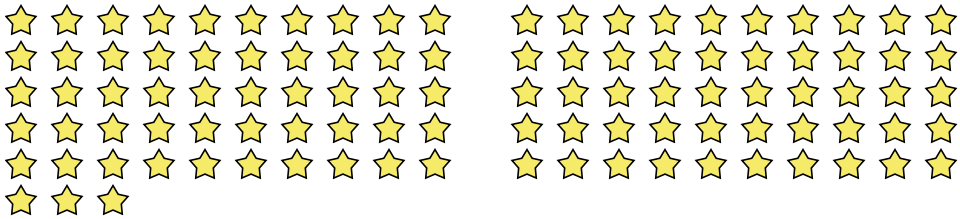

5) 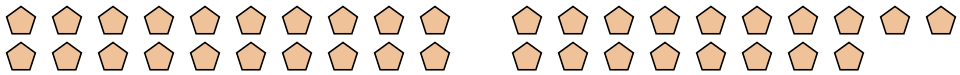

Ответы

1. 73
2. 56
3. 84
4. 103
5. 38

1-5	80	60	40	20	0