Написание задач на умножение Имя:

Определите, как нужно изобразить численно данные задачи.

обр)

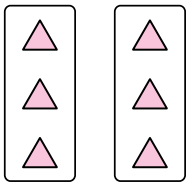

1)

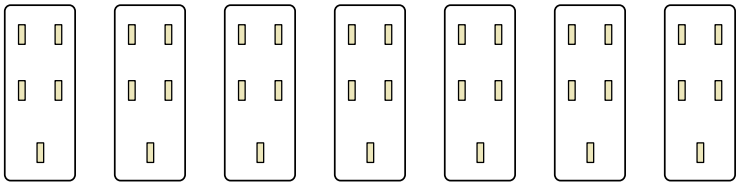

2)

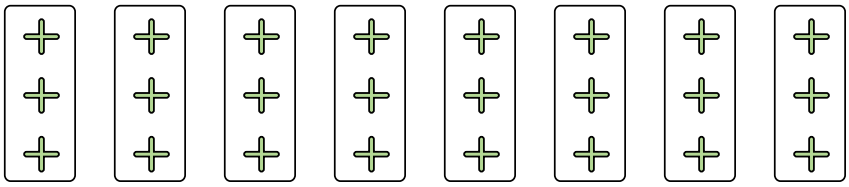

3)

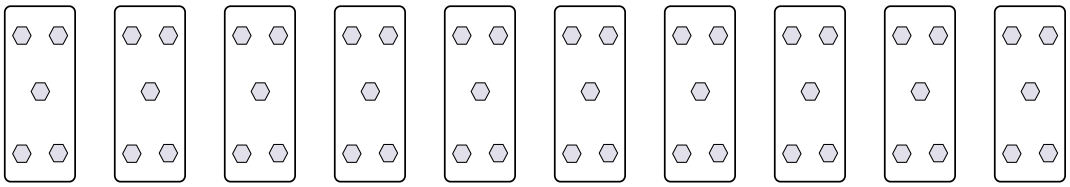

4)

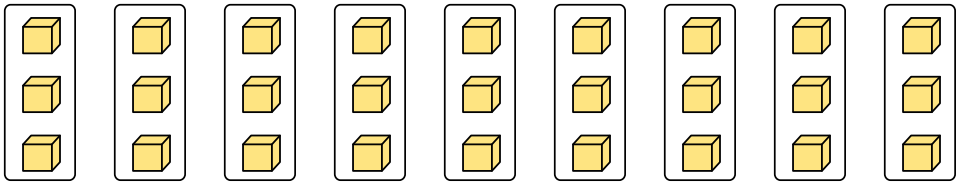

5)

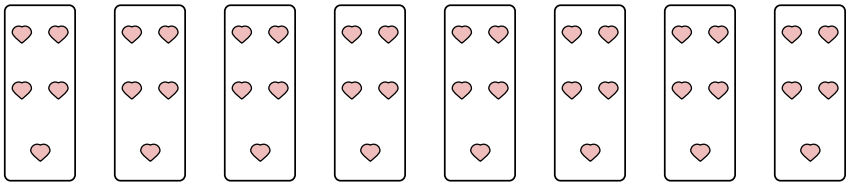

6)

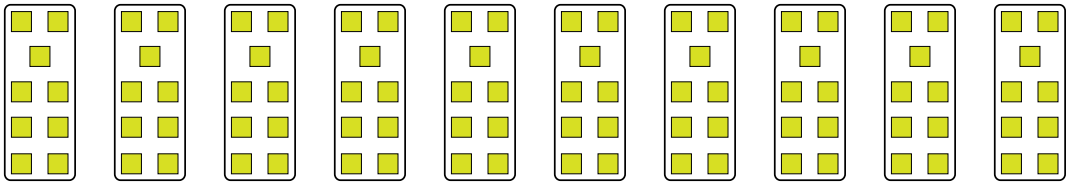

7)

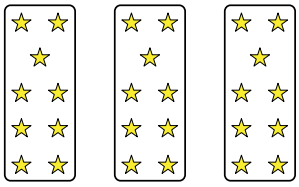

8)

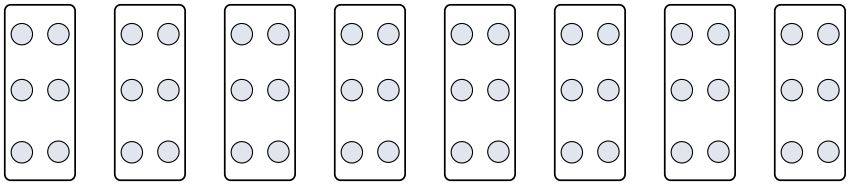

Ответы

обр $2\times3=6$

1. _____
2. _____
3. _____
4. _____
5. _____
6. _____
7. _____
8. _____

1-8	88	75	63	50	38	25	13	0

Определите, как нужно изобразить численно данные задачи.

обр)

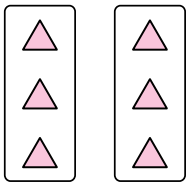

1)

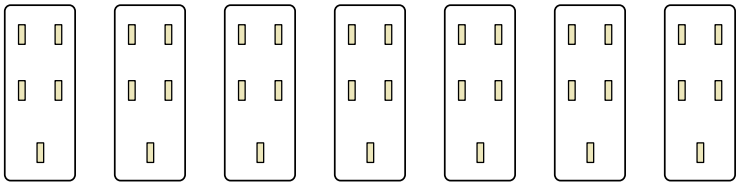

2)

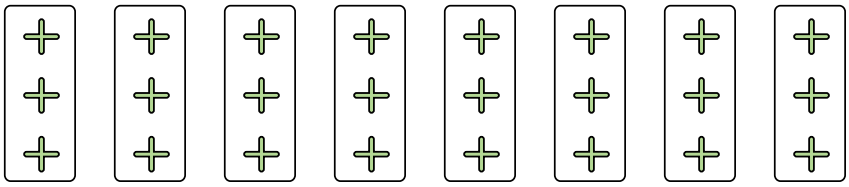

3)

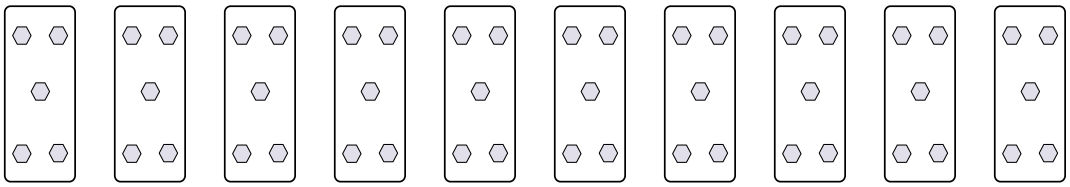

4)

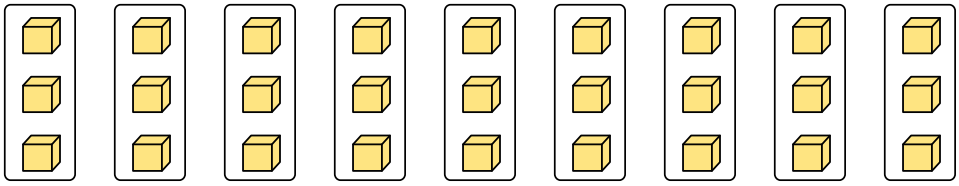

5)

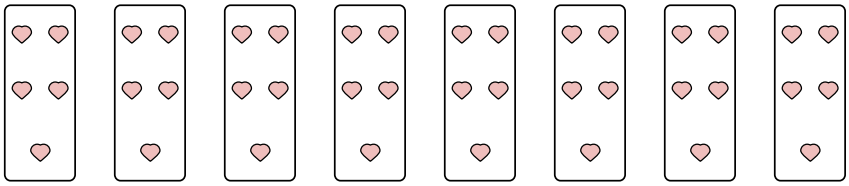

6)

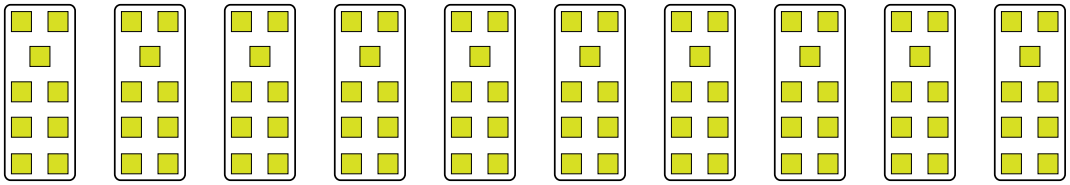

7)

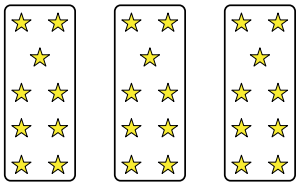

8)

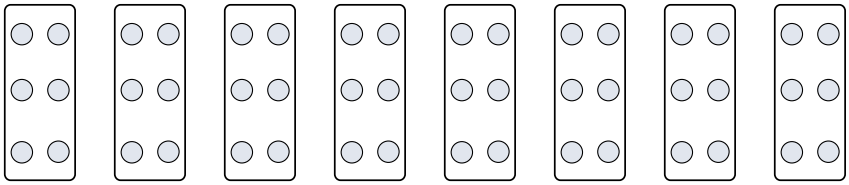

Ответы

обр	2×3=6
1.	7×5=35
2.	8×3=24
3.	10×5=50
4.	9×3=27
5.	8×5=40
6.	10×9=90
7.	3×9=27
8.	8×6=48

1-8	88	75	63	50	38	25	13	0