**Определите, как нужно изобразить численно данные задачи.**

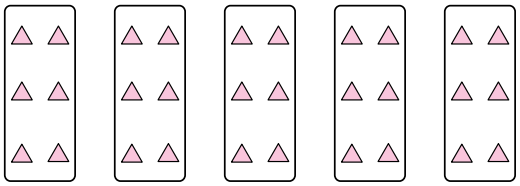

**обр)**

**1)**

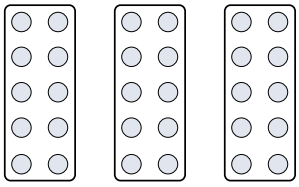

**2)**

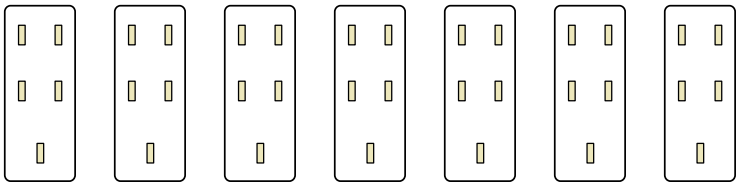

**3)**

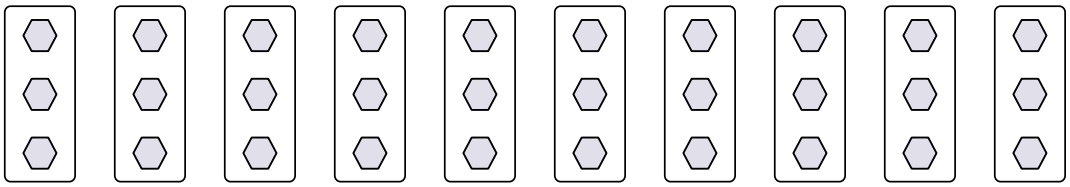

**4)**

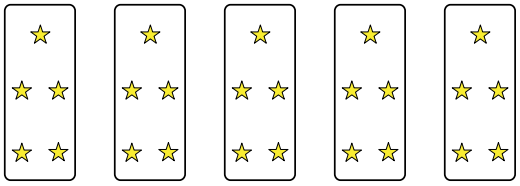

**5)**

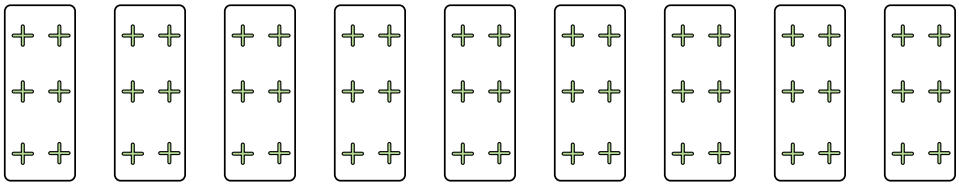

**6)**

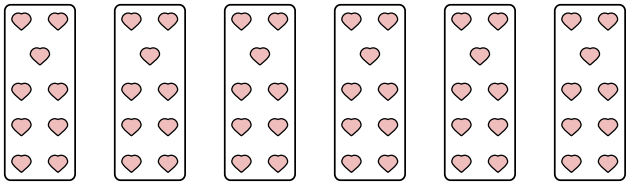

**7)**

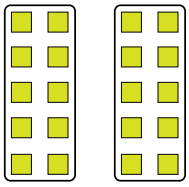

**8)**

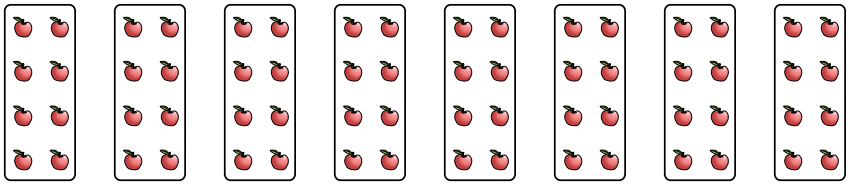

## Ответы

обр $5\times6=30$

1. _____
2. _____
3. _____
4. _____
5. _____
6. _____
7. _____
8. _____



| 1-8 | 88 | 75 | 63 | 50 | 38 | 25 | 13 | 0 |
|---|---|---|---|---|---|---|---|---|

**Определите, как нужно изобразить численно данные задачи.**

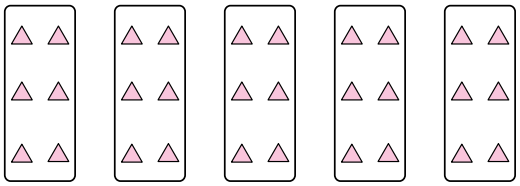

**обр)**

**1)**

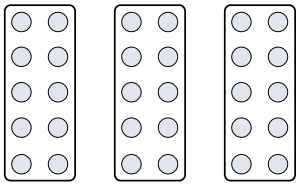

**2)**

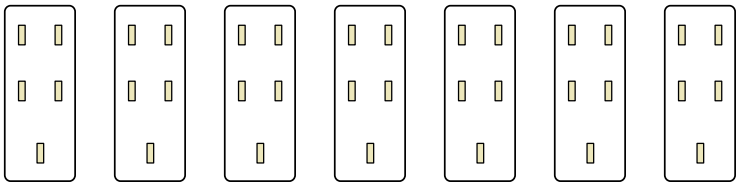

**3)**

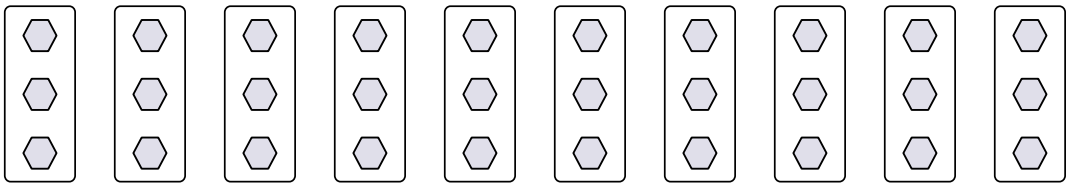

**4)**

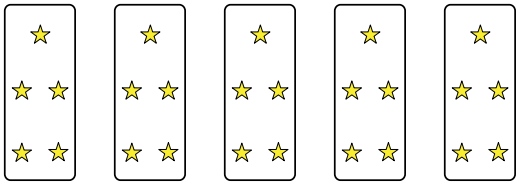

**5)**

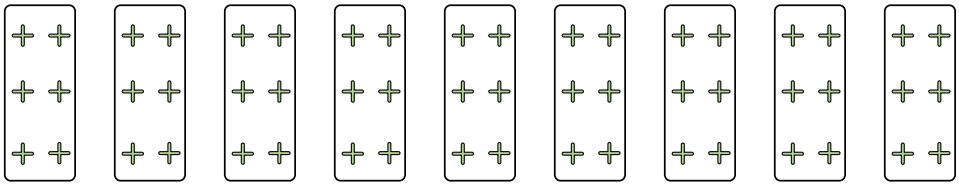

**6)**

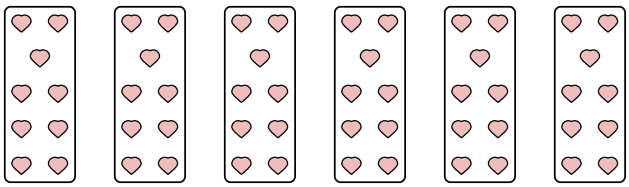

**7)**

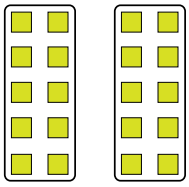

**8)**

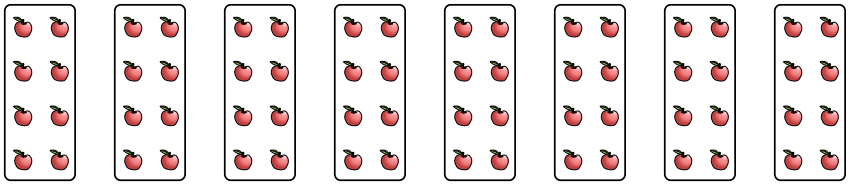

## Ответы

обр 5×6=30

1. 3×10=30
2. 7×5=35
3. 10×3=30
4. 5×5=25
5. 9×6=54
6. 6×9=54
7. 2×10=20
8. 8×8=64



| 1-8 | 88 | 75 | 63 | 50 | 38 | 25 | 13 | 0 |
|---|---|---|---|---|---|---|---|---|