Определите, как нужно изобразить численно данные задачи.

обр)

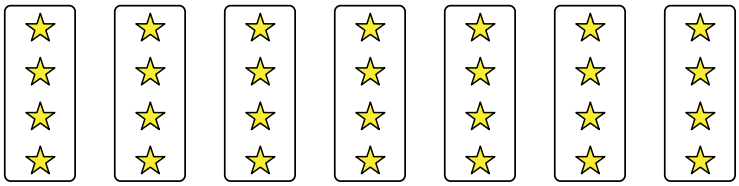

1)

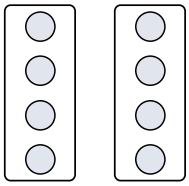

2)

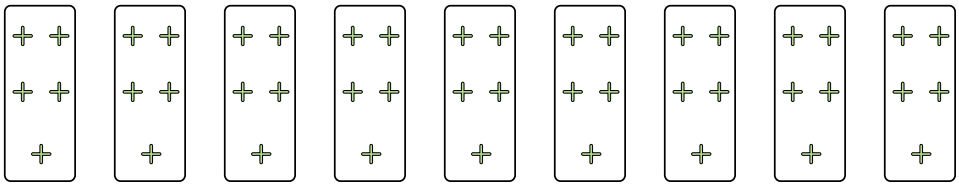

3)

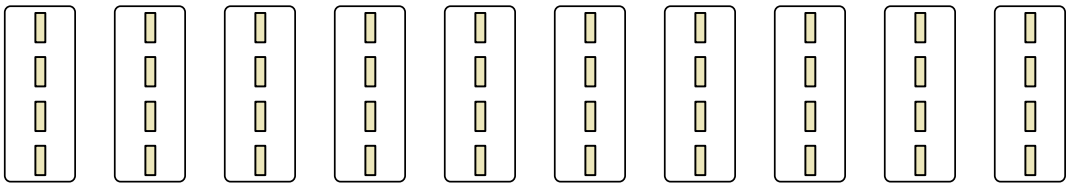

4)

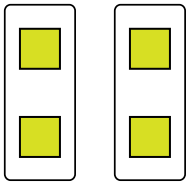

5)

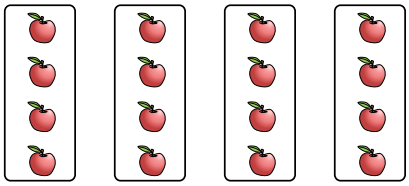

6)

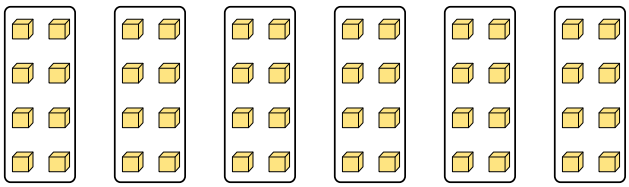

7)

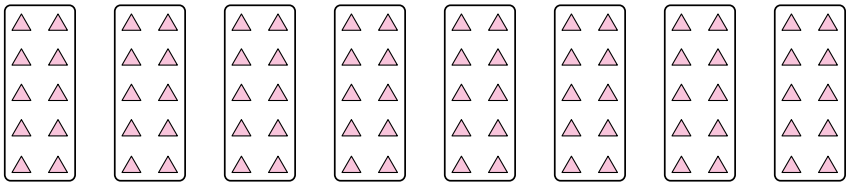

8)

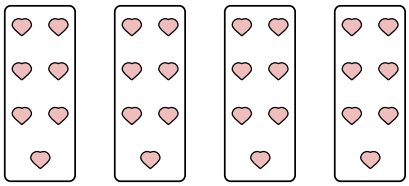

Ответы

обр $7\times4=28$

1. _____
2. _____
3. _____
4. _____
5. _____
6. _____
7. _____
8. _____

1-8	88	75	63	50	38	25	13	0

Определите, как нужно изобразить численно данные задачи.

обр)

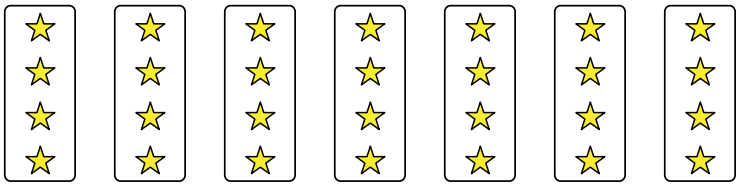

1)

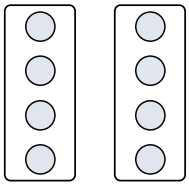

2)

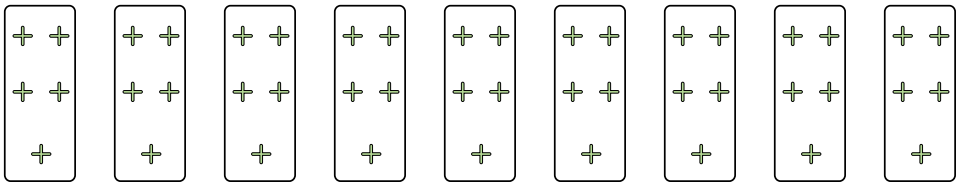

3)

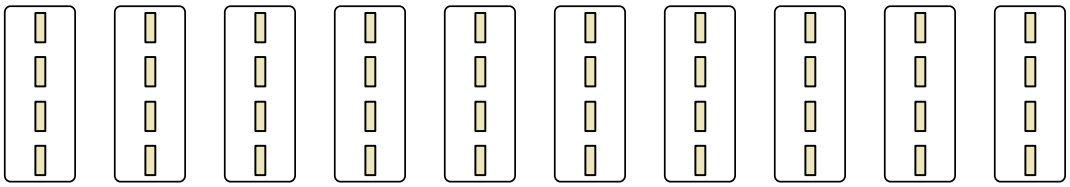

4)

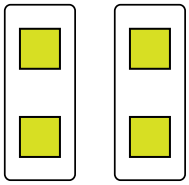

5)

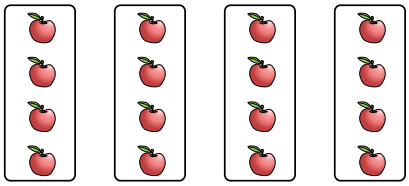

6)

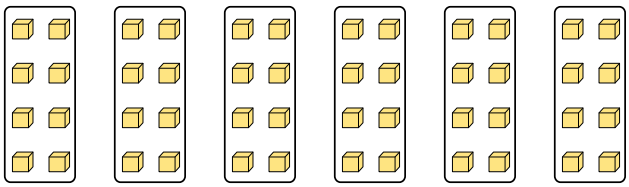

7)

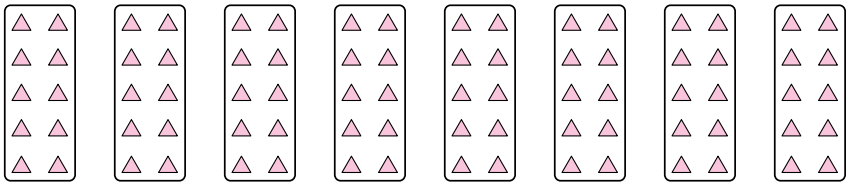

8)

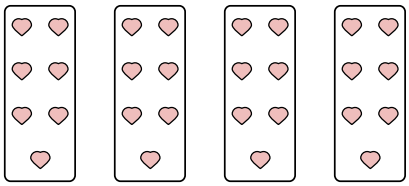

Ответы

обр	7×4=28
1.	2×4=8
2.	9×5=45
3.	10×4=40
4.	2×2=4
5.	4×4=16
6.	6×8=48
7.	8×10=80
8.	4×7=28

1-8	88	75	63	50	38	25	13	0