Определите, как нужно изобразить численно данные задачи.

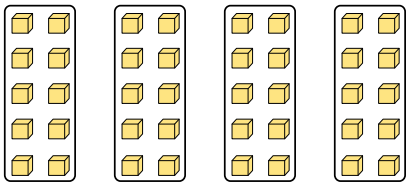

обр)

1)

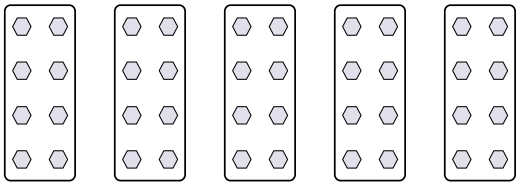

2)

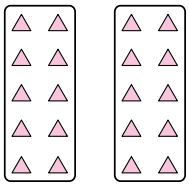

3)

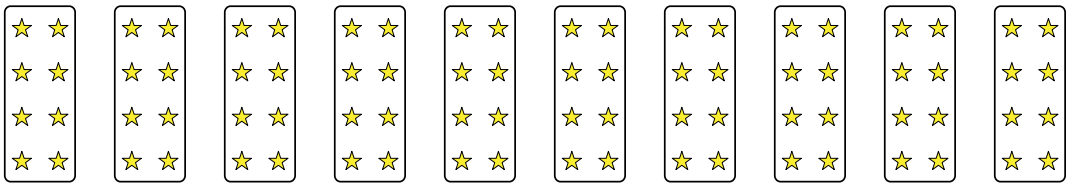

4)

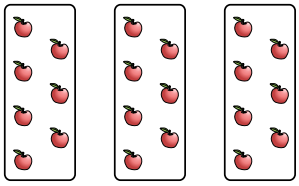

5)

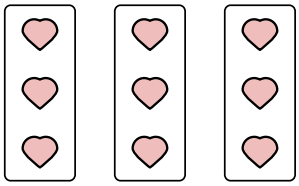

6)

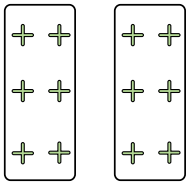

7)

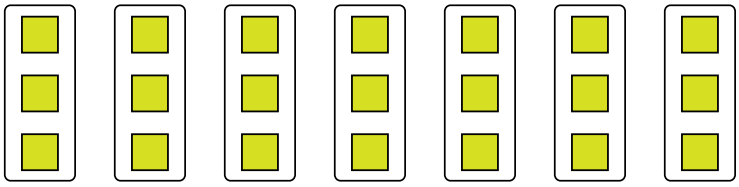

8)

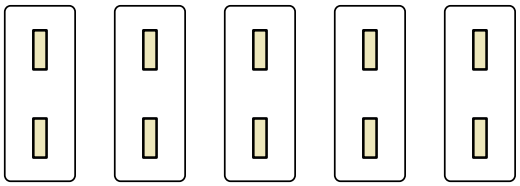

Ответы

обр 4×10=40

1. _____
2. _____
3. _____
4. _____
5. _____
6. _____
7. _____
8. _____

1-8	88	75	63	50	38	25	13	0

Определите, как нужно изобразить численно данные задачи.

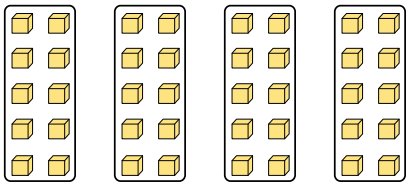

обр)

1)

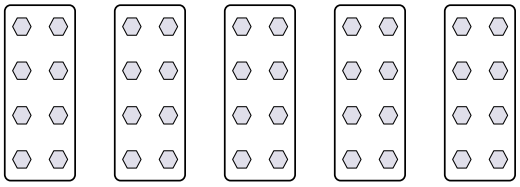

2)

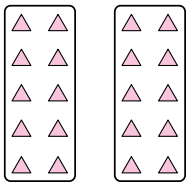

3)

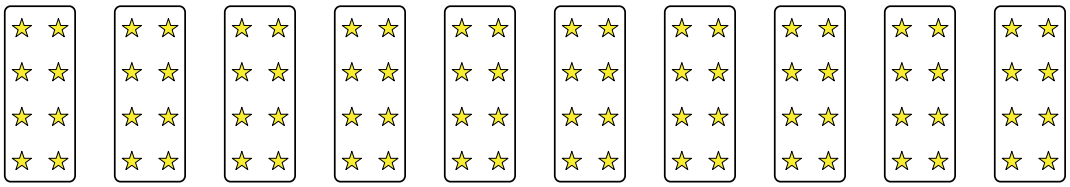

4)

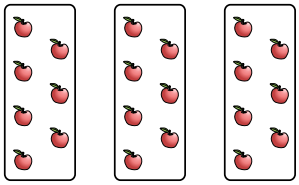

5)

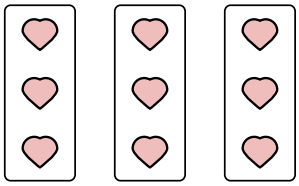

6)

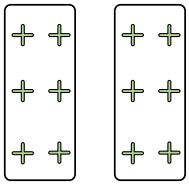

7)

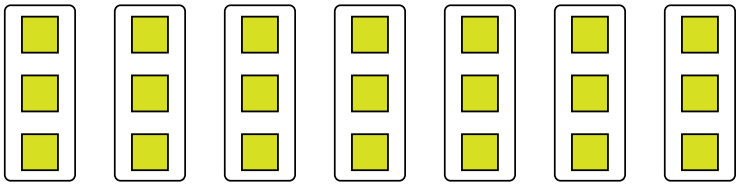

8)

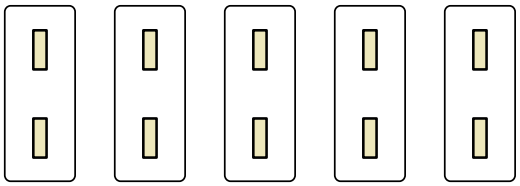

Ответы

обр 4×10=40

1. 5×8=40
2. 2×10=20
3. 10×8=80
4. 3×7=21
5. 3×3=9
6. 2×6=12
7. 7×3=21
8. 5×2=10

1-8	88	75	63	50	38	25	13	0