Определите, как нужно изобразить численно данные задачи.

обр)

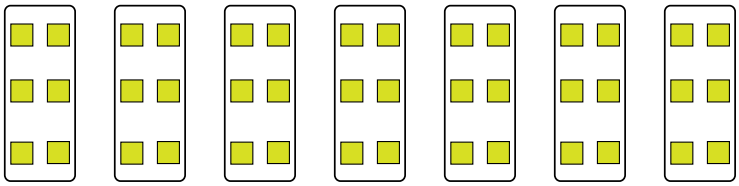

1)

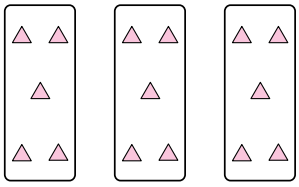

2)

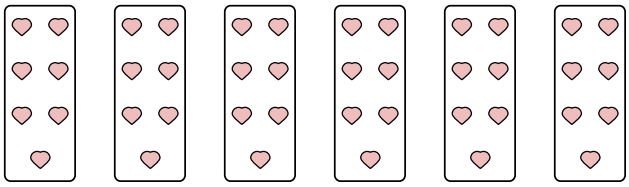

3)

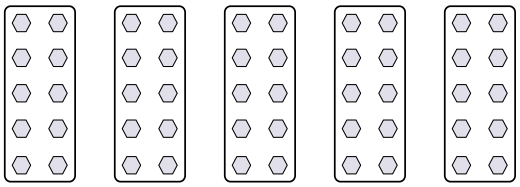

4)

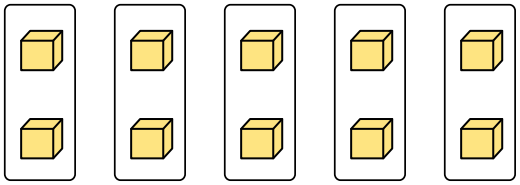

5)

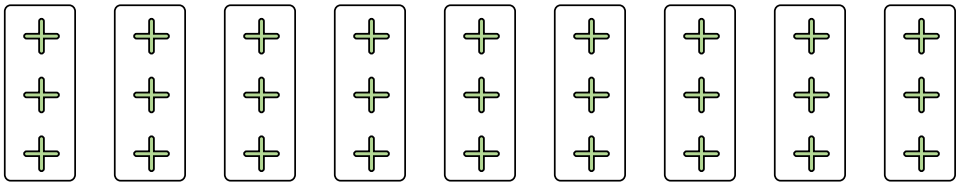

6)

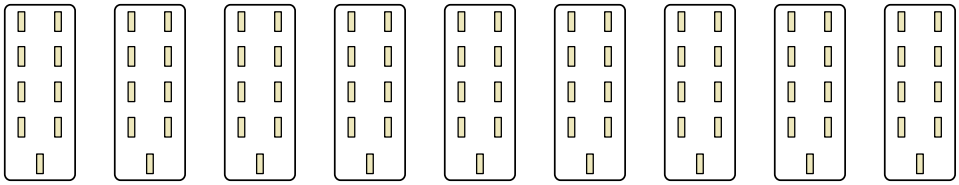

7)

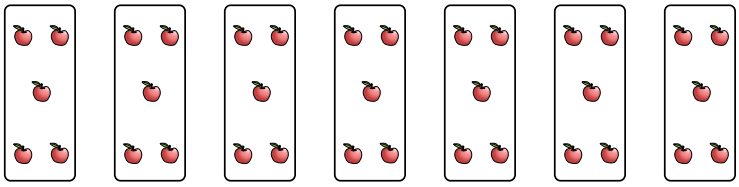

8)

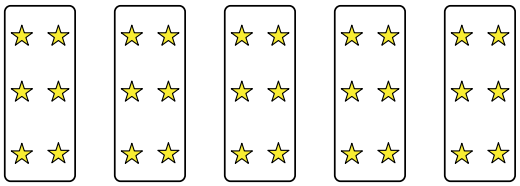

Ответы

обр $7\times6=42$

1. _____
2. _____
3. _____
4. _____
5. _____
6. _____
7. _____
8. _____

1-8	88	75	63	50	38	25	13	0

Определите, как нужно изобразить численно данные задачи.

обр)

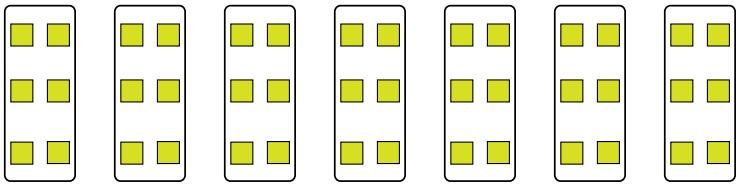

1)

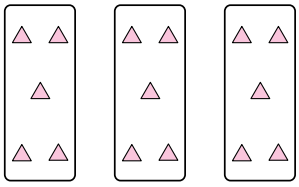

2)

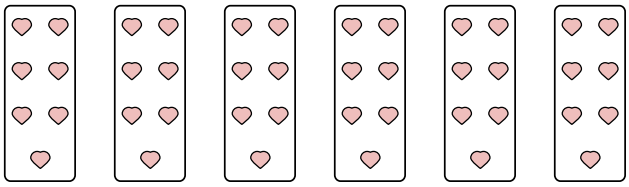

3)

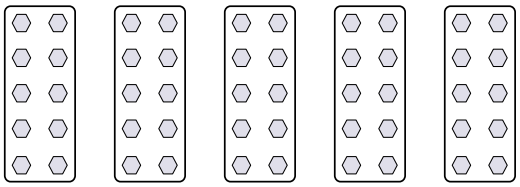

4)

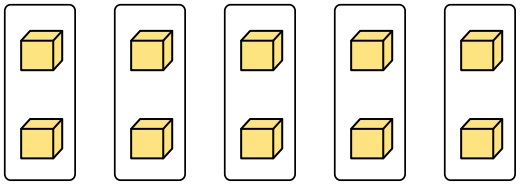

5)

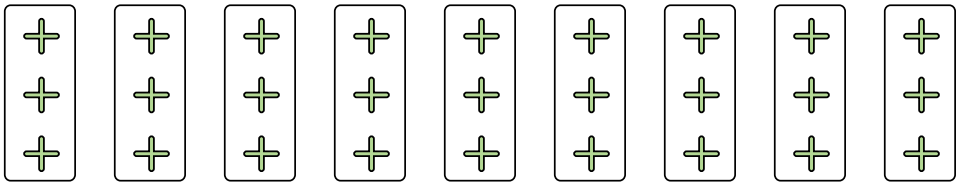

6)

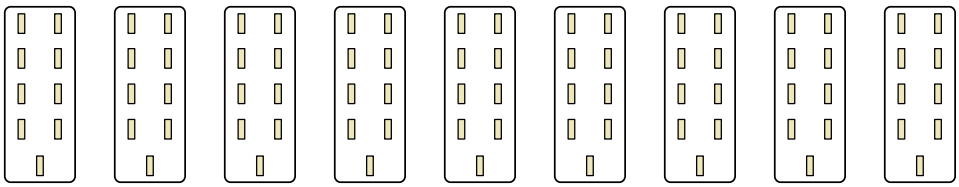

7)

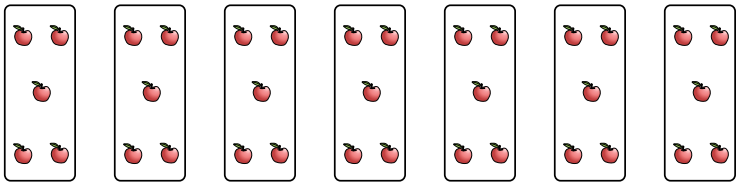

8)

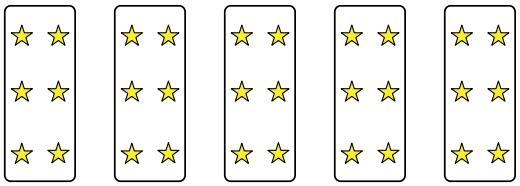

Ответы

обр	7×6=42
1.	3×5=15
2.	6×7=42
3.	5×10=50
4.	5×2=10
5.	9×3=27
6.	9×9=81
7.	7×5=35
8.	5×6=30

1-8	88	75	63	50	38	25	13	0