Написание задач на умножение

Имя:

Определите, как нужно изобразить численно данные задачи.

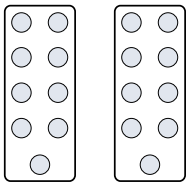

обр)

1)

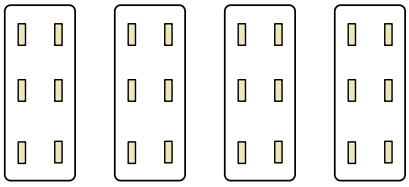

2)

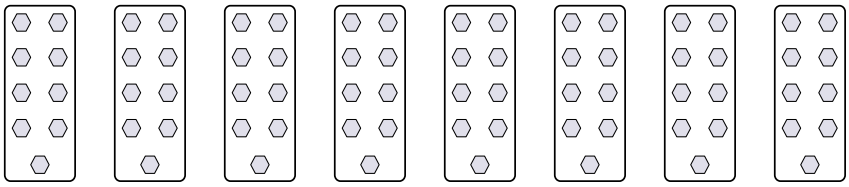

3)

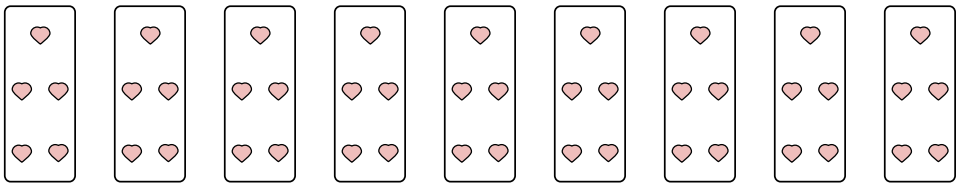

4)

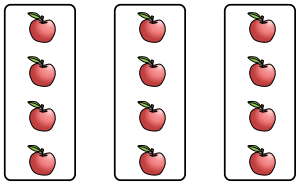

5)

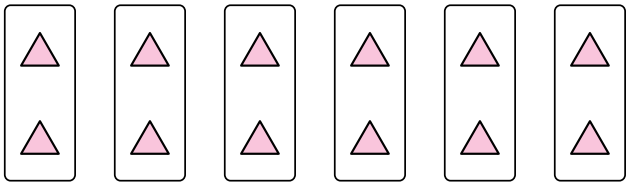

6)

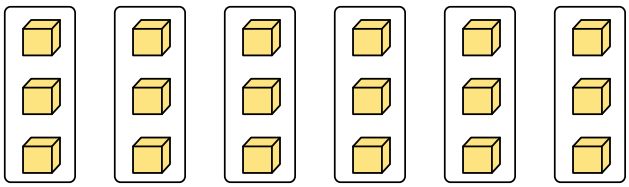

7)

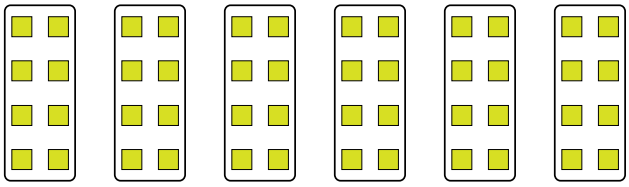

8)

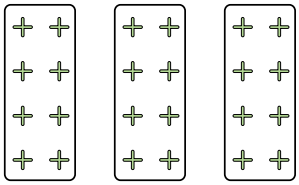

Ответы

обр $2\times9=18$

1. _____
2. _____
3. _____
4. _____
5. _____
6. _____
7. _____
8. _____

1-8	88	75	63	50	38	25	13	0

Написание задач на умножение

Имя: **Ключ к правильным ответам**

Определите, как нужно изобразить численно данные задачи.

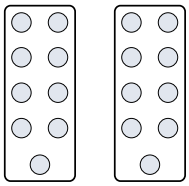

обр)

1)

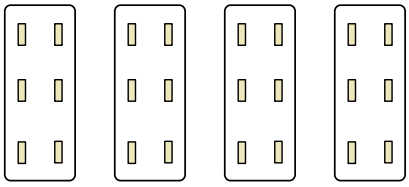

2)

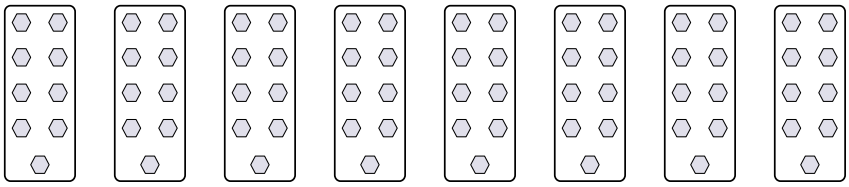

3)

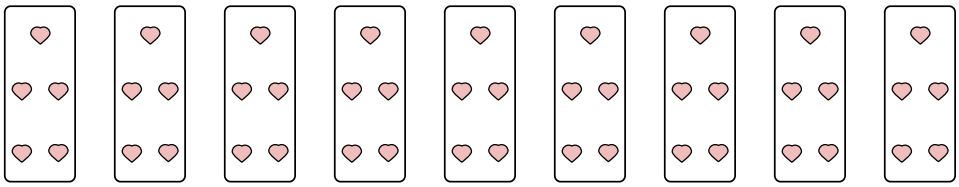

4)

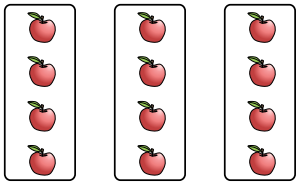

5)

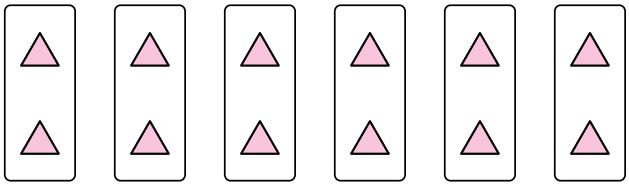

6)

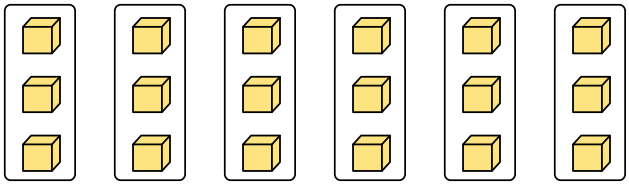

7)

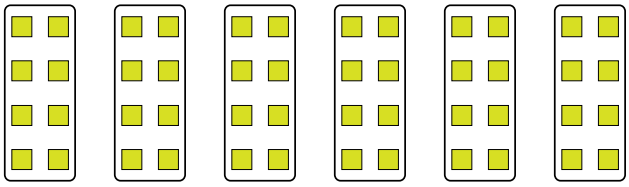

8)

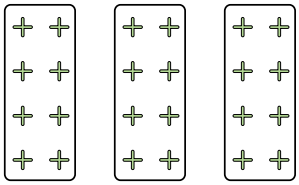

Ответы

обр	2×9=18
1.	4×6=24
2.	8×9=72
3.	9×5=45
4.	3×4=12
5.	6×2=12
6.	6×3=18
7.	6×8=48
8.	3×8=24

1-8	88	75	63	50	38	25	13	0